Engr 210 AA **-- Engineering Graphics**
Lab #12 – AUXILIARY VIEWS

Download a copy of the file Lab12.dwg from WebAccess.

Problem1:

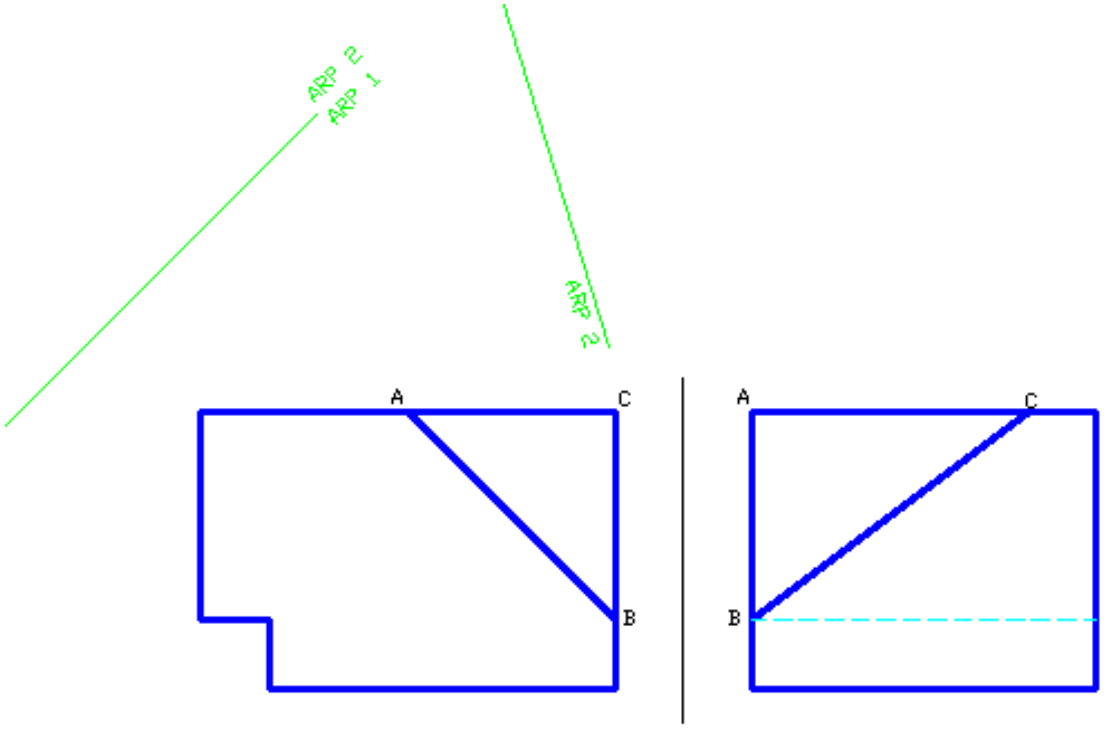

Given the complete front and right-side views of the object,

a. Construct a primary auxiliary view for the indicated auxiliary reference plane (ARP1). Show all visible and hidden lines.
b. Construct a secondary auxiliary view for ARP2 as indicated. Show all visible and hidden lines.

2.

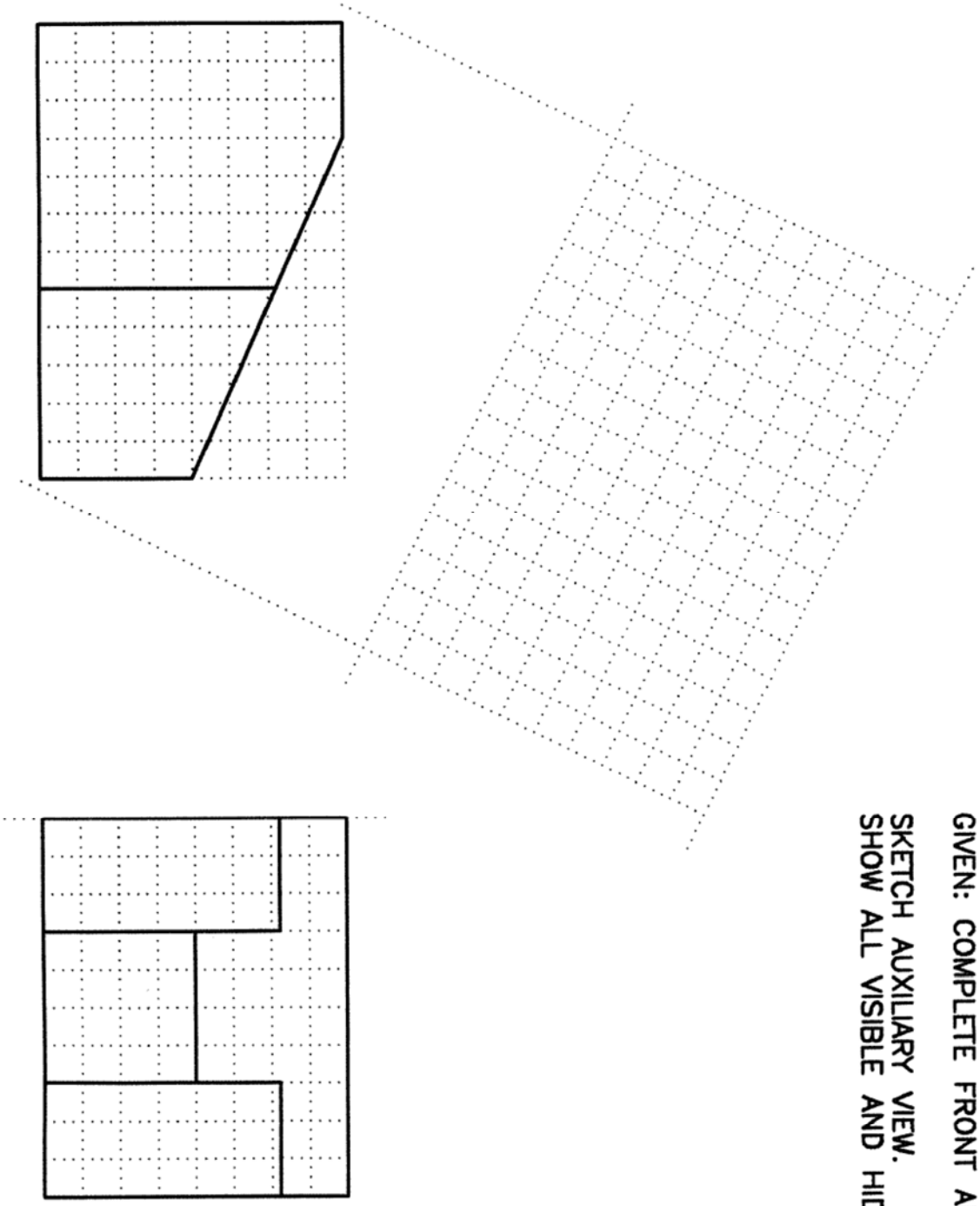

Draw the indicated auxiliary view (paper and pencil).